DIBUJAR LAS 4 FIGURAS EN ISOMÉTRICO Y SUS VISTAS PLANAS

COMPLETA LAS PARTES QUE FALTAN SABIENDO QUE SON FIGURAS DE 3X3X3 cm

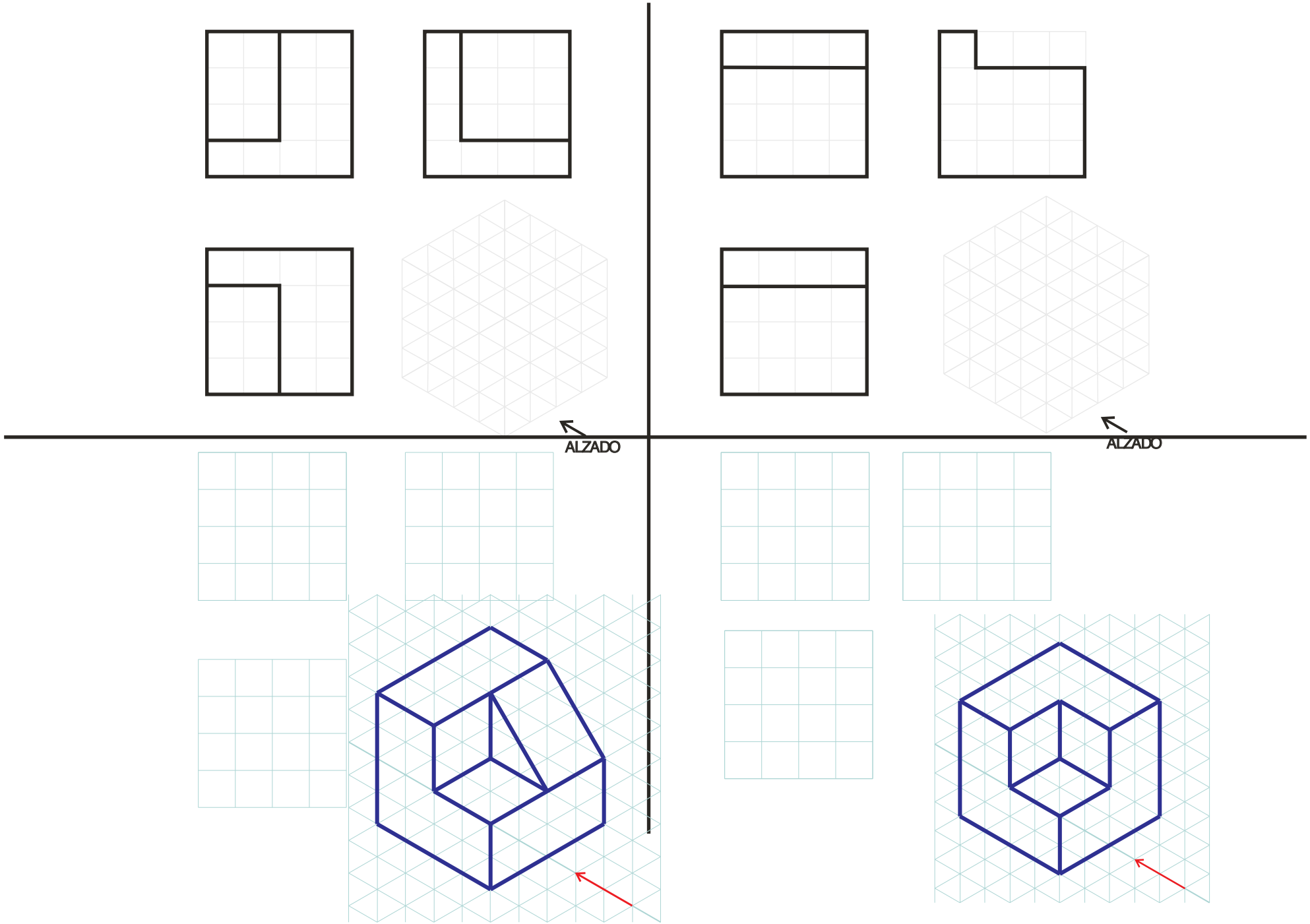